Name:

Chill & Char's Telling Time Quest

Help Chill & Char figure out which clock shows the correct time by circling the right answer!

1.

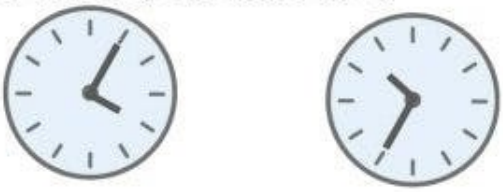

Which clock shows **4:05?**

2.

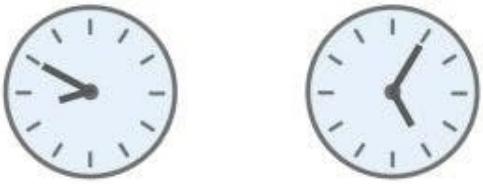

Which clock shows **8:50?**

3.

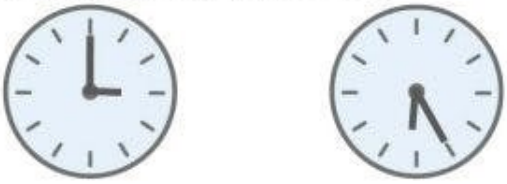

Which clock shows **6:25?**

4.

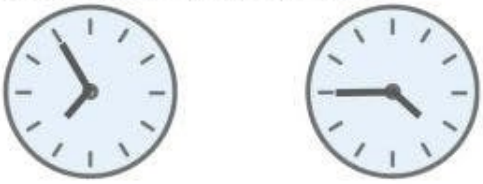

Which clock shows **4:45?**

5.

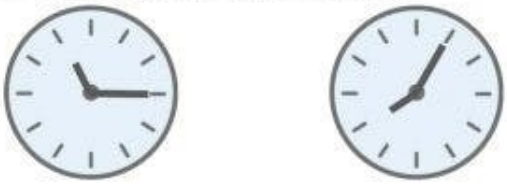

Which clock shows **11:15?**

6.

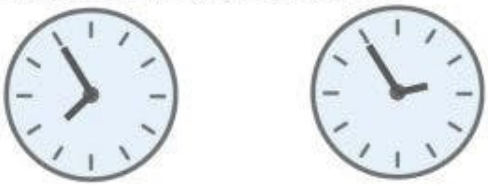

Which clock shows **7:55?**

7.

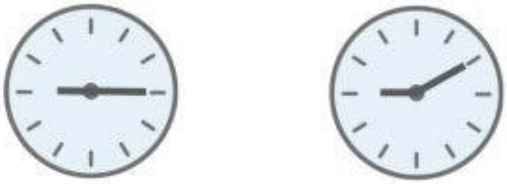

Which clock shows **9:10?**

8.

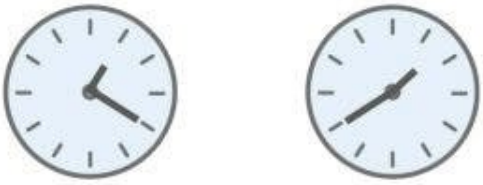

Which clock shows **1:40?**

9.

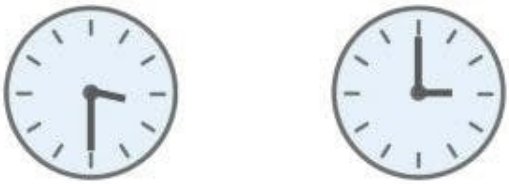

Which clock shows **3:30?**

10.

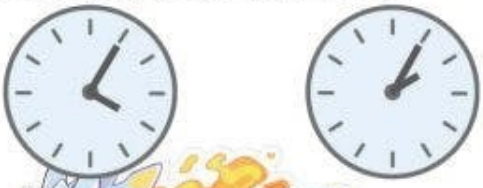

Which clock shows **2:05?**

11.

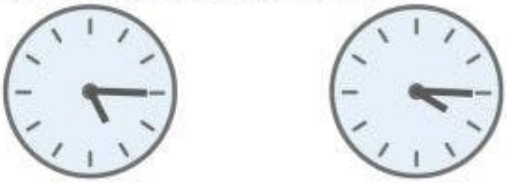

Which clock shows **5:15?**

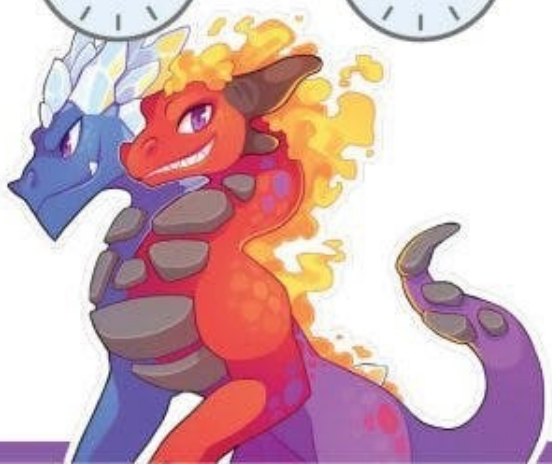

prodigy

Multiplication Facts to 100 (A)

Find each product.

10 × 3	6 × 2	10 × 10	4 × 8	4 × 9	4 × 4
10 × 8	4 × 3	2 × 7	5 × 7	8 × 4	3 × 9
4 × 7	7 × 10	3 × 3	6 × 8	5 × 6	3 × 4
2 × 4	8 × 3	5 × 10	3 × 2	6 × 4	3 × 8
3 × 6	2 × 8	7 × 9	9 × 8	8 × 10	2 × 9
10 × 4	5 × 5	6 × 7	9 × 3	10 × 5	3 × 5

Using nouns

Grade 2 Grammar Worksheet

Circle the nouns (11 of them!).

holiday	jump	queen	wrench	popcorn
towel	lunch	use	hobby	haircut
take	bricks	cracker	ride	mitten

Complete the sentences using nouns from above.

1. The kids eat _____ outside in the summer.
2. My dad used a _____ to fix the leak.
3. I had a _____ before having my picture taken.
4. If Amy marries a king she will be a _____.
5. We go to brunch on every _____.
6. Joe's favorite _____ is coin collecting.
7. They always get _____ at the movies.
8. I love the crunch of a _____.
9. Bill needs a _____ to dry off after his swim.
10. The house is built with red_____.

SUMMER WORD SEARCH

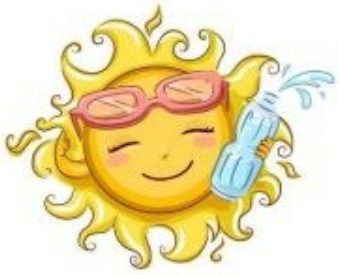

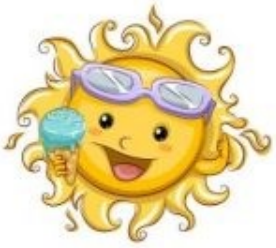

J	A	N	B	A	R	B	E	C	U	E	F	R	V	E
G	U	P	I	S	H	E	Y	T	S	R	P	U	A	A
I	R	L	W	U	F	A	M	I	L	Y	O	P	C	D
S	C	R	Y	M	N	C	U	E	I	U	H	C	A	E
P	L	E	X	M	O	H	S	G	S	H	O	R	T	S
R	S	L	C	E	R	F	U	N	U	E	T	S	I	U
I	U	A	E	R	T	E	K	M	A	S	I	U	O	N
N	N	X	O	C	E	A	N	R	S	O	T	N	N	G
K	S	H	T	U	I	A	R	Q	E	P	B	S	S	L
L	C	S	H	S	P	B	M	S	A	I	I	H	E	A
E	R	S	W	I	M	M	I	N	G	C	C	I	A	S
R	E	I	B	L	P	R	E	J	U	N	E	N	S	S
V	E	U	R	I	O	L	O	G	Y	I	P	E	I	E
G	N	W	T	S	O	H	Z	A	S	C	O	S	D	S
N	C	E	A	F	L	I	P	F	L	O	P	S	E	D

AUGUST	ICE POP	SHORTS
BARBECUE	JULY	SPRINKLER
BEACH	JUNE	SUMMER
FAMILY	OCEAN	SUNGLASSES
FLIPFLOPS	PICNIC	SUNSCREEN
FUN	POOL	SUNSHINE
HOT	RELAX	SWIMMING
ICE CREAM	SEASIDE	VACATION

© ACRAZYFAMILY.COM **FOR PERSONAL USE ONLY!**

Answer Key!

Name_____

HOW LONG IS IT?

Use the rulers to measure each object to the nearest 1/4 inch. Mark your answer on the ruler and write it next to the object. Good luck!

5 inches

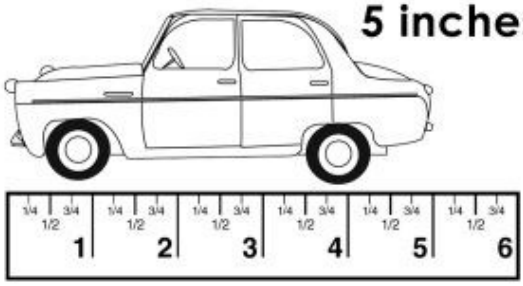

2 inches

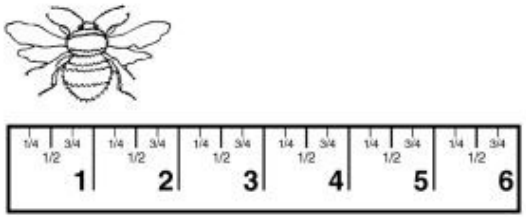

1 3/4 inches

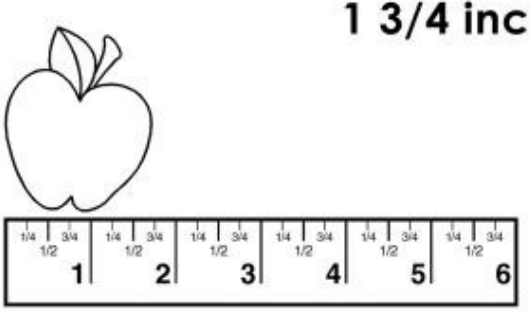

2 1/4 inches

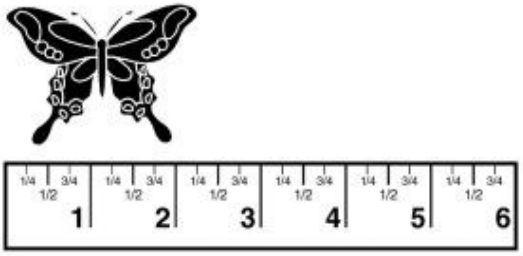

3 1/4 inches

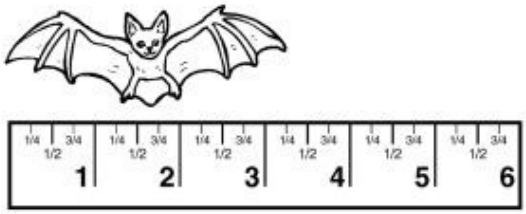

1 1/2 inches

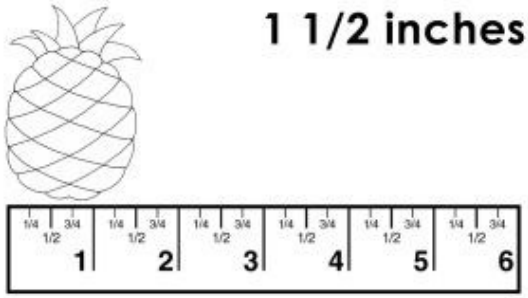

4 3/4 inches

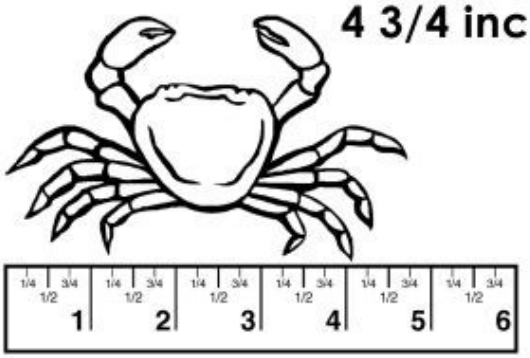

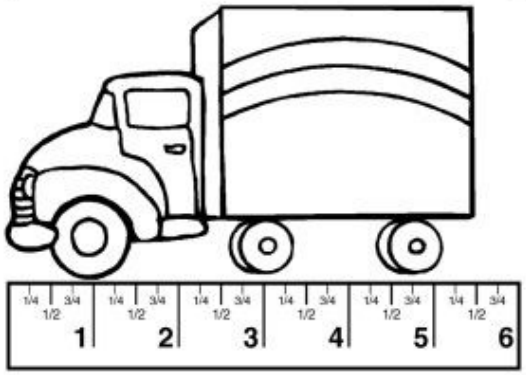

5 1/2 inches

Squarehead TEACHERS

ANTONYM

Learners' Planet

Name: _____ **Date:** ____/____/_____ **Score**_____

WORKSHEET-1

(1) Choose the antonym of underlined word.

I sold my old bike to Lusy.

A. expensive B. new C. bought D. opened

(2) Choose the antonym of underlined word.

Maria forgot her password.

A. opened B. wider C. small D. remembered

(3) Choose the antonym of underlined word.

My father told me to give some food to the poor lady.

A. big B. rich C. drop D. ugly

(4) Choose the antonym of underlined word.

School will be closed on Monday.

A. opened B. celebrate C. finished D. near

(5) Choose the antonym of underlined word.

There is a big mall near the Chicago Airport.

A. deep B. far C. shallow D. enjoy

(6) Choose the antonym of underlined word.

Deepak's jokes can make everyone laugh.

A. happily B. angry C. false D. cry

(7) Choose the antonym of underlined word.

I am sure she was telling the truth.

A. true B. correct C. lie D. again

(8) Choose the antonym of underlined word.

We had lots of fun in the movie.

A. bored B. great C. scream D. shy

Name Date

TELLING THE TIME TO 5 MINUTES SHEET 3

For each time, you need to either draw in the hands or write the time.
The first one is done for you.

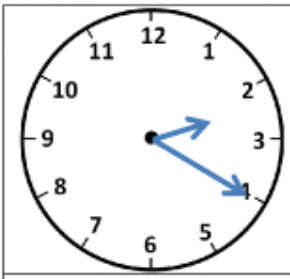	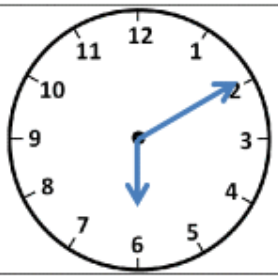	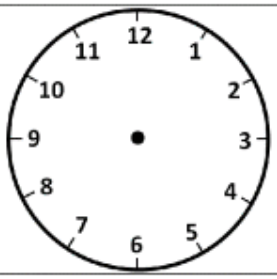	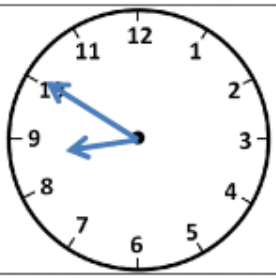
2:20		4:25	
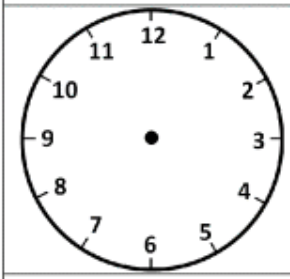	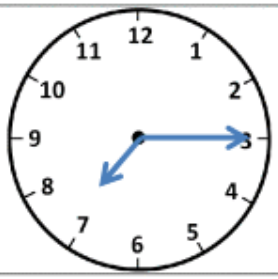	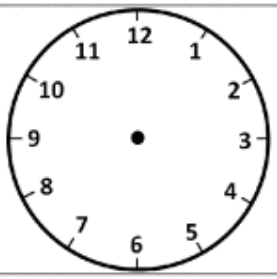	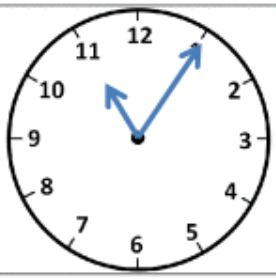
12:30		9:35	
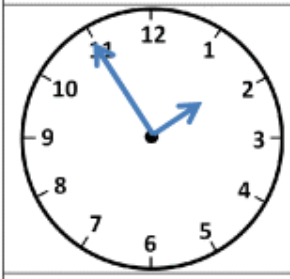	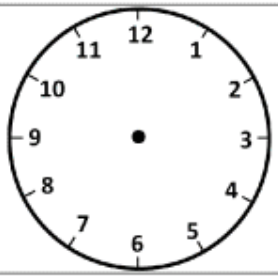	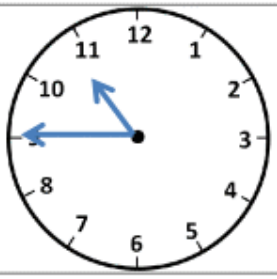	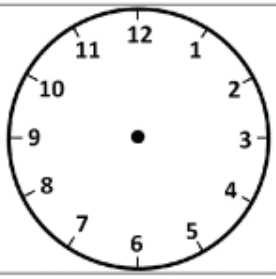
	3:40		5:00
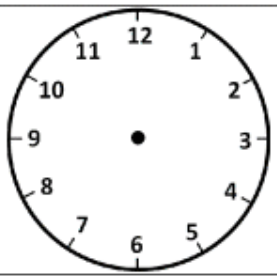	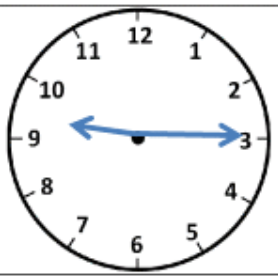	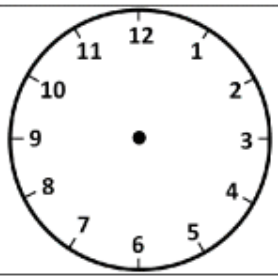	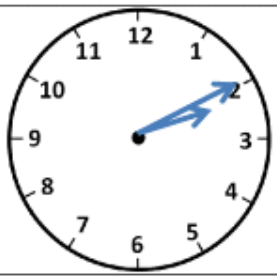
7:35		12:50	

Free Math Sheets, Math Games and Math Help
MATH-SALAMANDERS.COM

Name: _____

IREAD WORDS

A	B	C	D	E	F	G	H	I	J	K	L	M
8	22	25	9	14	15	4	23	18	17	3	24	7

N	O	P	Q	R	S	T	U	V	W	X	Y	Z
11	2	5	12	20	19	21	6	26	1	16	10	13

___ ___ ___ ___ ___ ___ ___ ___
2 5 5 2 19 18 21 14

___ ___ ___ ___ ___ ___ ___ ___ ___ ___ ___ ___
25 2 11 21 14 16 21 25 24 6 14 19

___ ___ ___ ___ ___ ___ ___ ___ ___
25 2 20 20 14 25 21 24 10

___ ___ ___ ___ ___ ___ ___ ___ ___
25 2 7 5 24 14 21 14 19

___ ___ ___ ___ ___ ___ ___ ___ ___ ___ ___ ___ ___
7 14 8 11 19 5 8 20 8 4 20 8 5 23

___ ___ ___ ___ ___ ___ ___ ___ ___ ___ ___
26 2 1 14 24 5 20 14 15 18 16

___ ___ ___ ___ ___ ___
19 6 15 15 18 16

Created using the Cryptogram Puzzle Generator on
Super Teacher Worksheets (www.superteacherworksheets.com)

Name: _____

A Meal For My Family

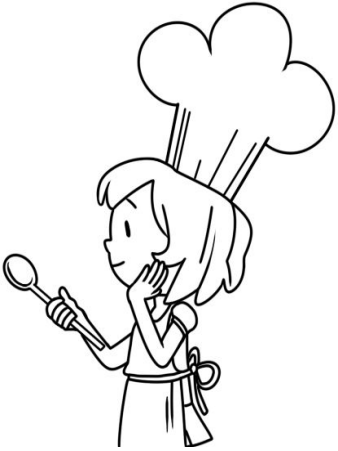

If you could cook any meal for your family, what would you make? Describe the meal and tell how you would make it.

_____

_____

_____

_____

_____

_____

_____

_____

_____

_____

_____

_____

_____

Name: _____

Daily Math Practice

C

021

Math Buzz

Fill in the missing numbers.

347, _____, _____, 350, 351

_____, 900, _____, 902, _____

508, 509, _____, _____, 512

Add. *Show your work*

Find the sum of 340 and 665.

_____

902 + 468 = _____

125
+ 588

The Dawkins family took a road trip. The first week, they drove 578 miles to Ocean City. The second week, they drove 488 miles to Cape Cod. How many total miles did the Dawkins family drive?

Show your work

answer: _____ **miles**

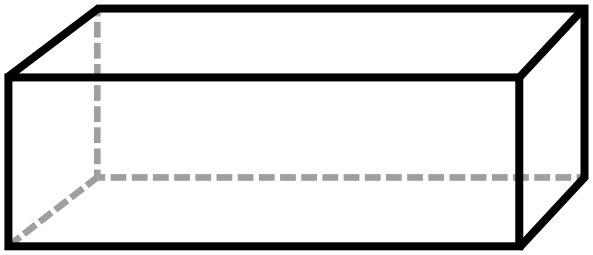

Choose the name of the shape.

cone | rectangular prism | cylinder

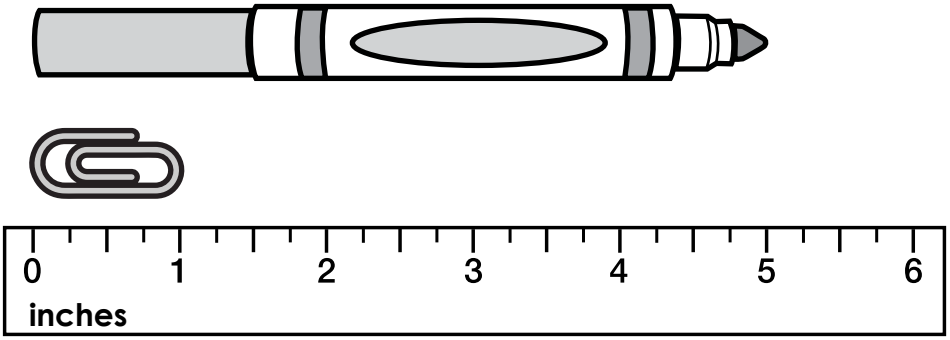

How much longer is the marker than the paper clip?

answer: _____ **inches**

Name: _____

Daily Math Practice

C

022

Math Buzz

Circle the even numbers.

21	50	63
49	92	38
14	76	85

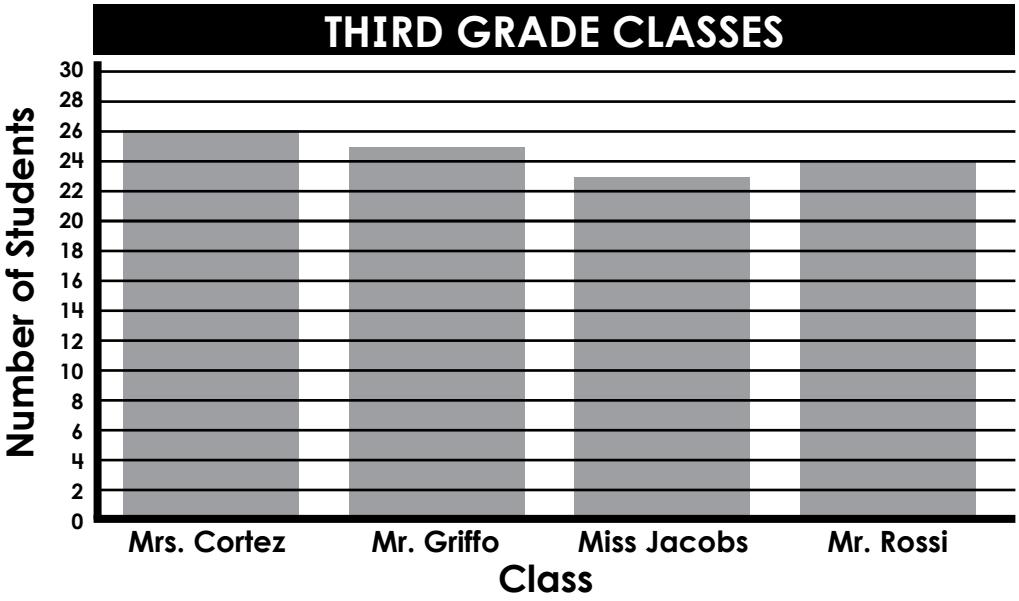

Draw a horizontal line to divide the rectangle into **halves**.

Draw a vertical line to divide the rectangle into **halves**.

How many students are in Mrs. Cortez's class?

_____

How many students are in Mr. Rossi's class?

_____

Which class has 25 students?

_____

Tyler checked out two books from the school library. The first book has 146 pages and the second book has 224 pages. How many more pages does the second book have?

Show your work

answer: _____ **pages**

Complete the pattern.

252, 262, 272, _____, _____

434, 444, 454, _____, _____

716, 726, 736, _____, _____

Name: _____

Daily Math Practice

C

023

Math Buzz

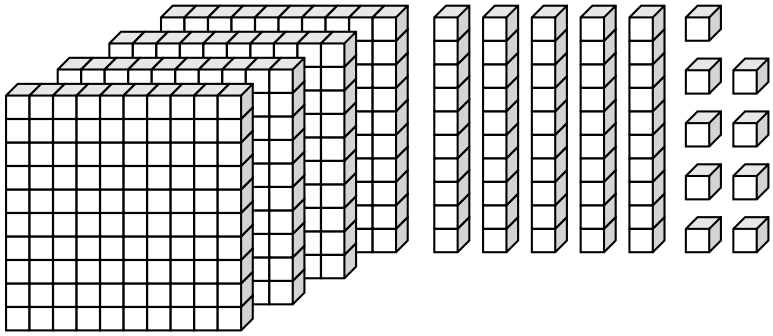

Count the blocks.

Standard Form: _____

Word Form: _____

_____

Expanded Form: _____

Round to the **nearest ten**.

38 _____ **193** _____

Round to the **nearest hundred.**

64 _____ **251** _____

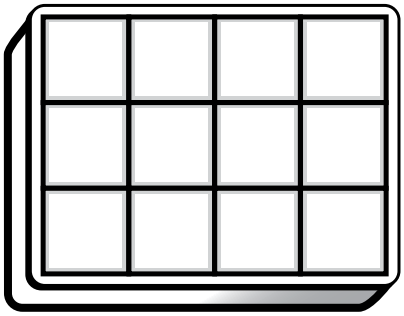

Mrs. Arroyo divided a pan of brownies into equal squares.

There are _____ rows.

There are _____ columns.

There are _____ squares.

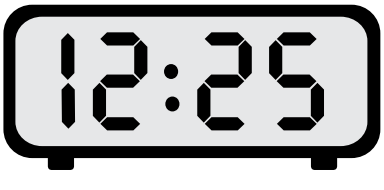

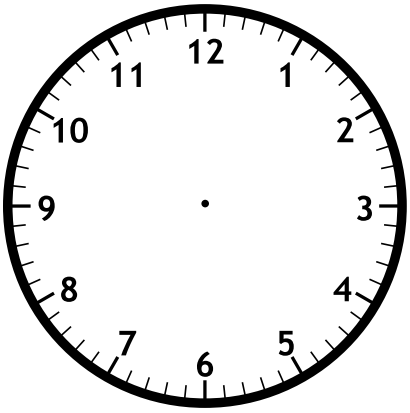

Draw the hands on the clock to match the time shown.

Draw a shape that has three sides and three angles.

Name: _____

Daily Math Practice

C

024

Math Buzz

Which piggy bank shows 37¢ using the fewest number of coins?

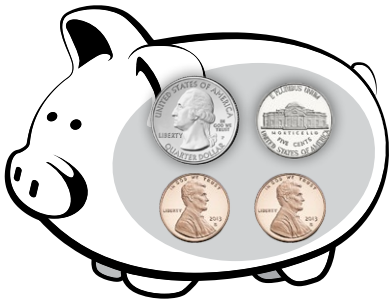

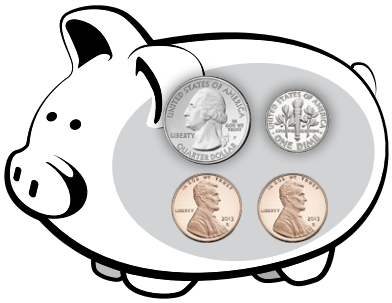

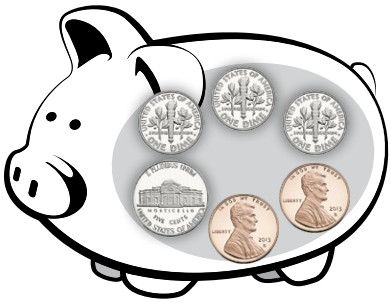

Circle the value of the underlined digits.

9<u>3</u>

9 90 900

2<u>4</u>5

4 40 400

There are 431 boys and 374 girls that attend Cloverdale Elementary School. How many students are there in all?

Show your work

answer: _____ **students**

Subtract. ***Show your work***

Find the difference between 976 and 529.

_____

834 – 123 = _____

728
– 529

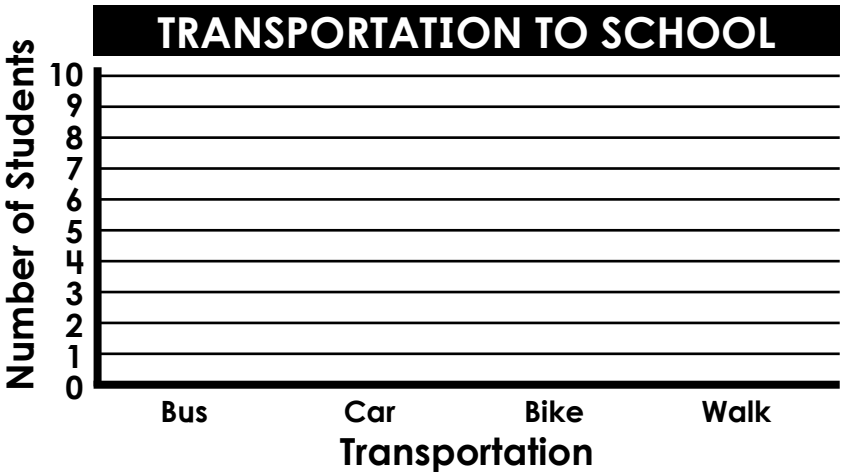

The tally chart shows the different types of transportation Miss Lang's students use to get to school. Use the data to complete the bar graph.

Transportation	Number of Students
Bus	~~IIII~~ IIII
Car	IIII
Bike	III
Walk	~~IIII~~ I

Name: _____

Daily Math Practice

C

025

Math Buzz

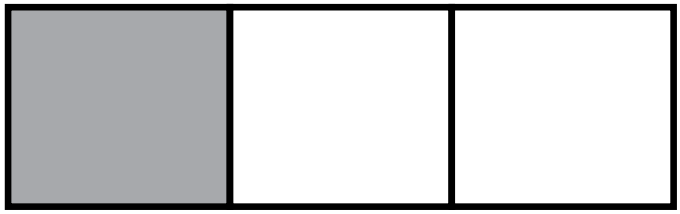

What fraction of the rectangle is shaded?

$\frac{1}{2}$ $\frac{1}{3}$ $\frac{1}{4}$

Draw a line to match each shape with its attribute.

circle	**4 sides**
triangle	**0 angles**
rectangle	**3 sides**

Order the numbers from **least to greatest.**

511 837 295

_____ _____ _____

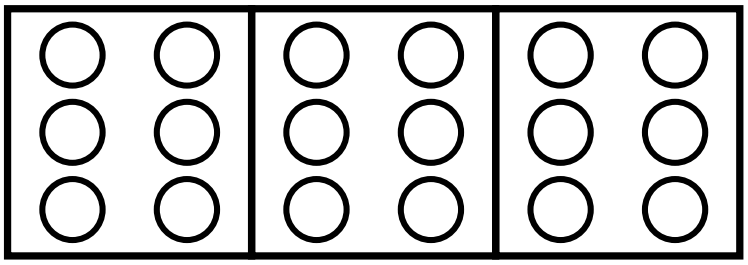

3 groups of 6 = _____

3 x 6 = _____

Lana and Malachi each ordered an ice cream cone with 3 scoops of ice cream. How many scoops of ice cream did they order altogether?

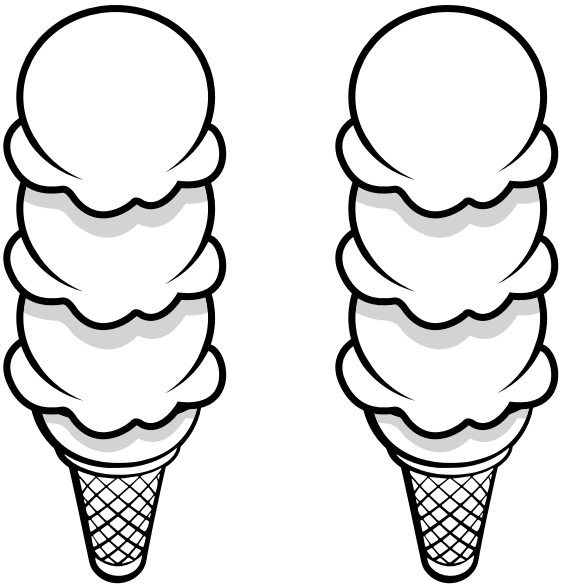

answer: _____ **scoops**

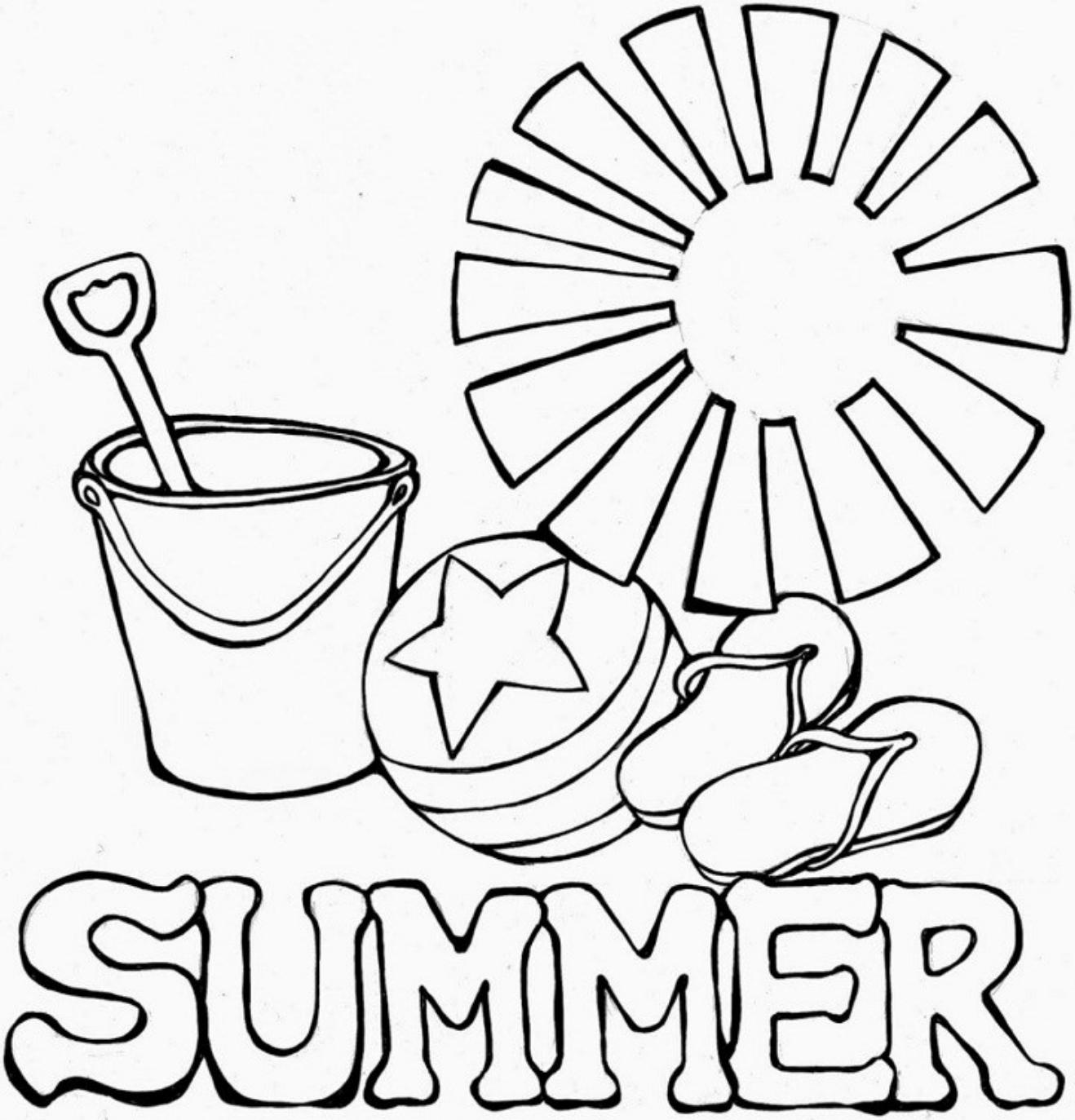
SUMMER

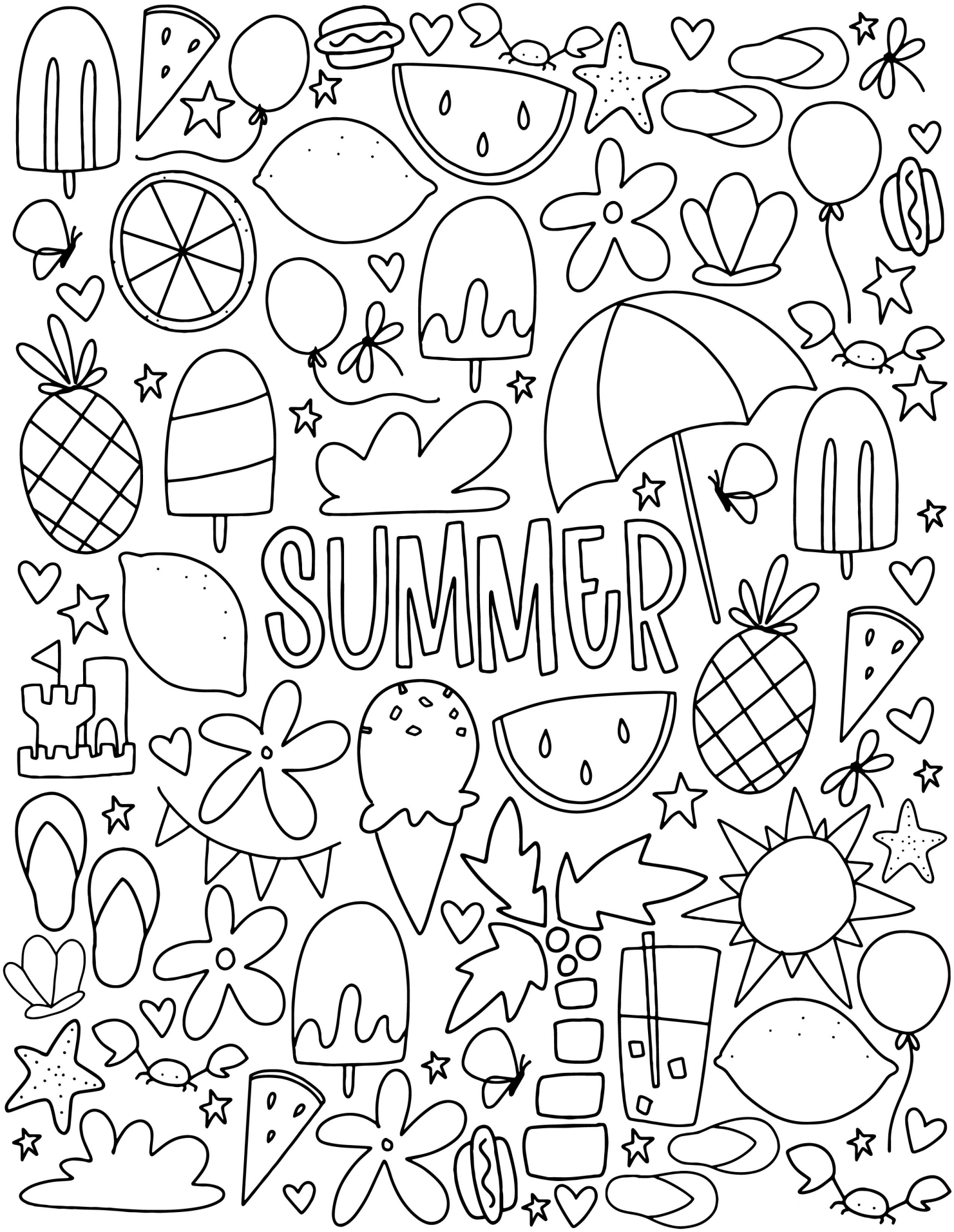
SUMMER